Make equal groups

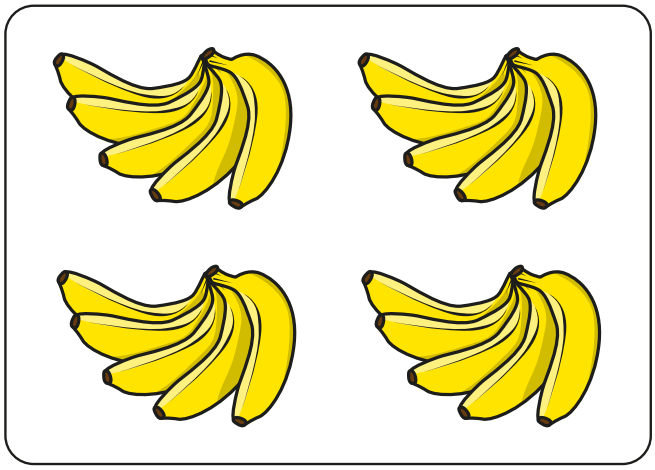

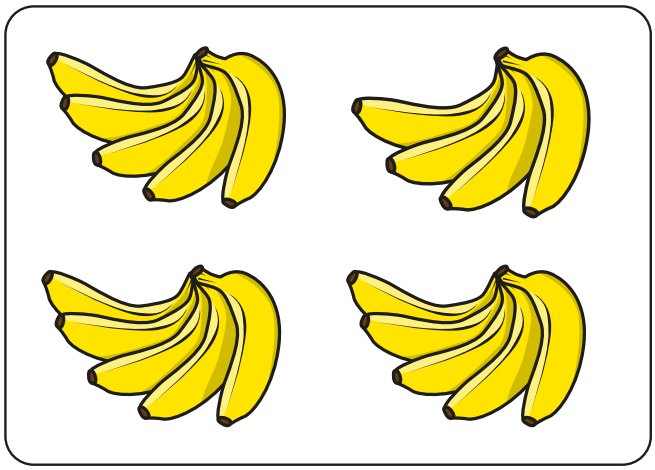

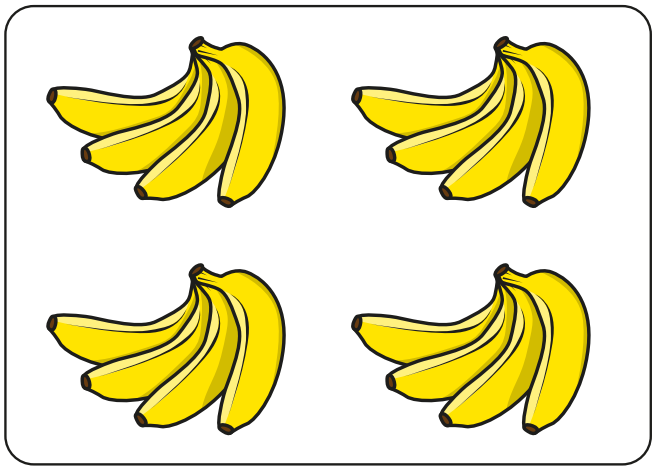

1 Match the pictures to the labels.

equal groups

unequal groups

2 Complete the sentences.

a)

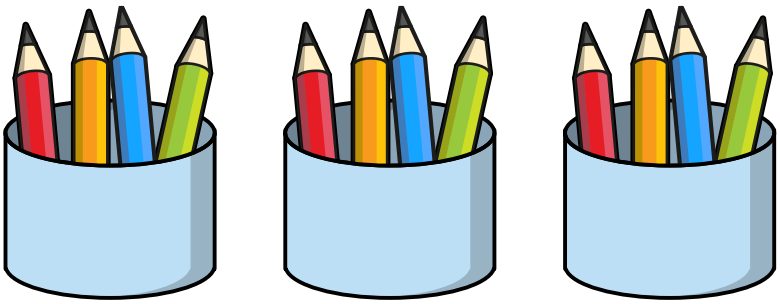

There are ☐ equal groups of ☐

b)

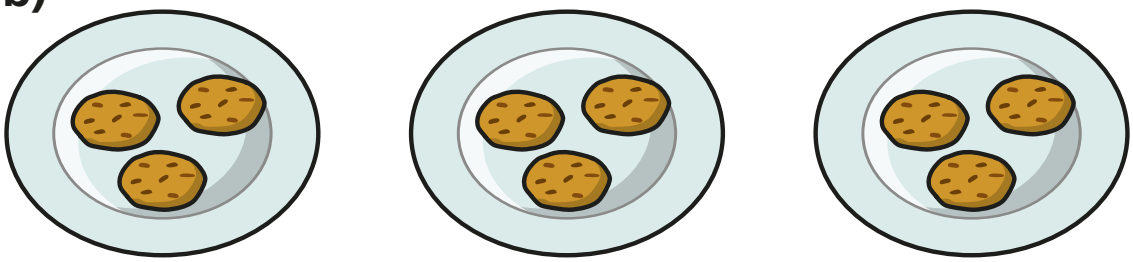

There are ☐ equal groups of ☐

3

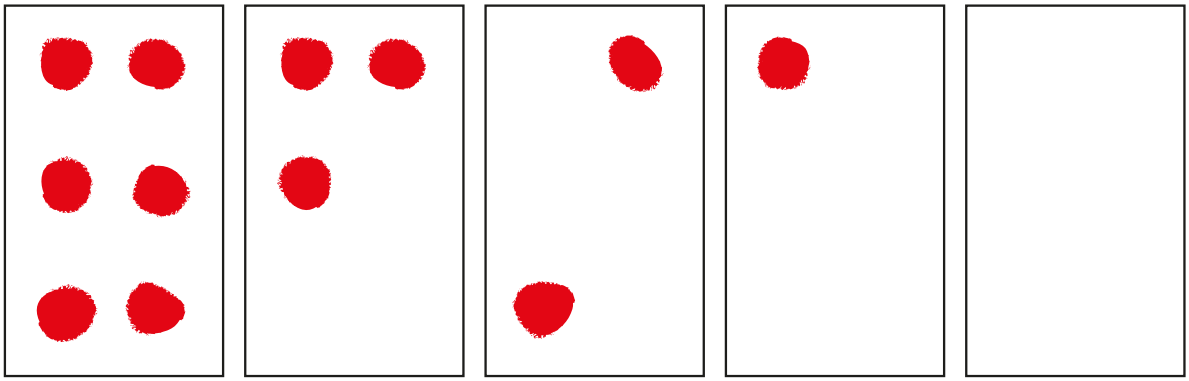

Kim is drawing 5 equal groups of 6

Finish Kim's drawing.

4

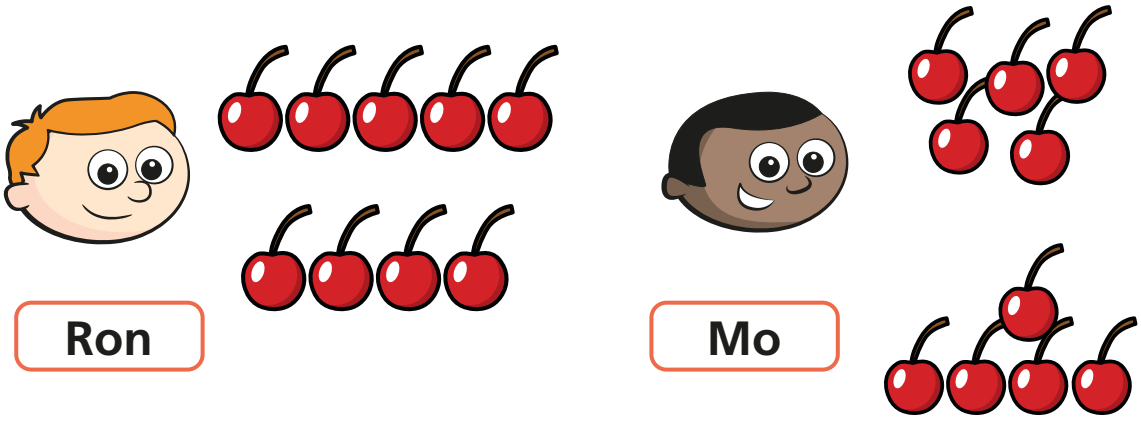

Ron and Mo have some cherries.

Who has made equal groups? _____

How do you know?

5 Use objects in your classroom to make these groups.

- 5 equal groups of 3
- 3 equal groups of 5
- 4 equal groups of 6
- 2 equal groups of 10

Talk about your answers.

© White Rose Maths 2020