# Make equal groups

**1** Complete the sentences.

**a)**

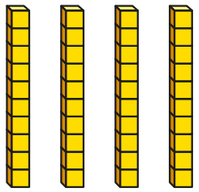

There are ☐ equal groups of 10

There are ☐ tens.

**b)**

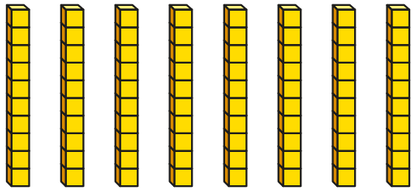

There are ☐ equal groups of 10

There are ☐ tens.

**c)**

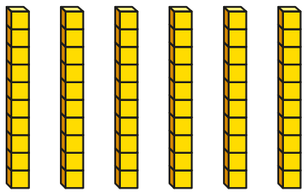

There are ☐ tens.

**2** The ten frames show equal groups.

**a)**

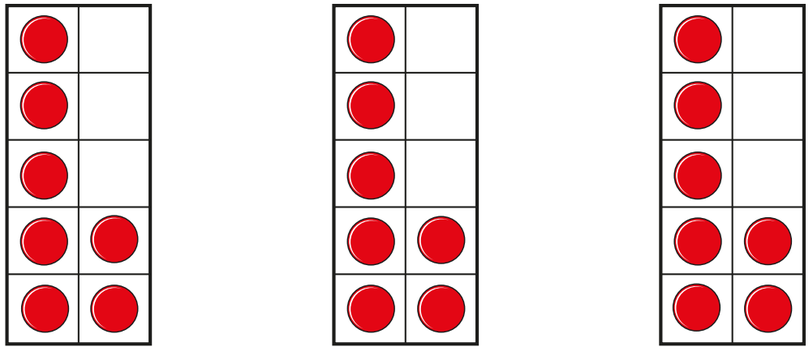

There are ☐ equal groups with ☐ in each group.

**b)**

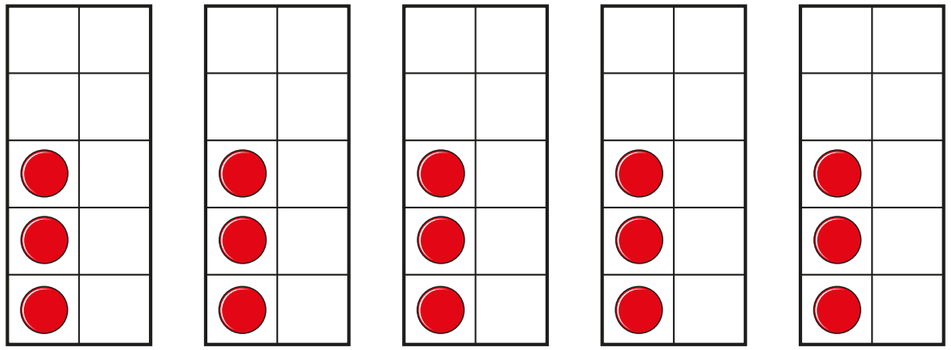

There are ☐ equal groups with ☐ in each group.

© White Rose Maths 2019

**3**

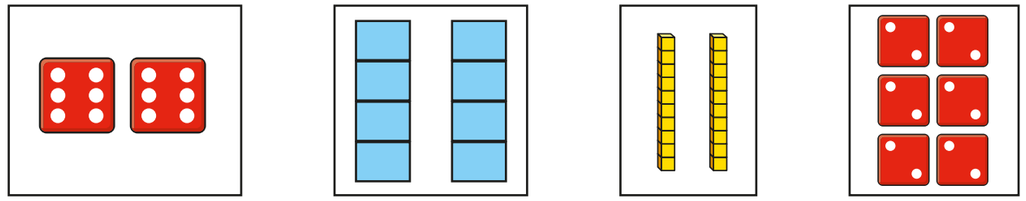

Match the equal groups.

| two 10s | 2 sixes | 6 twos | two 4s |
|---|---|---|---|

**4**

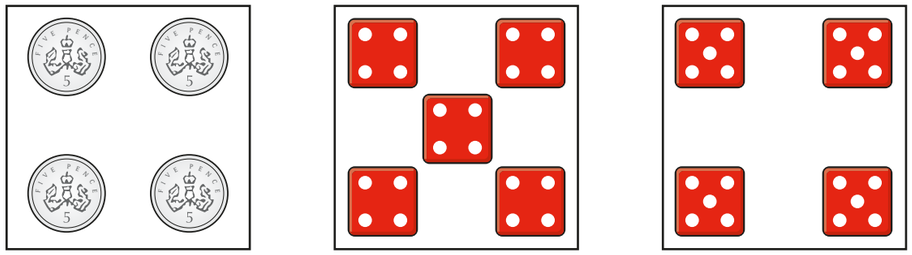

Which pictures represent 4 equal groups with 5 in each group?

Tick your answers.

**5**

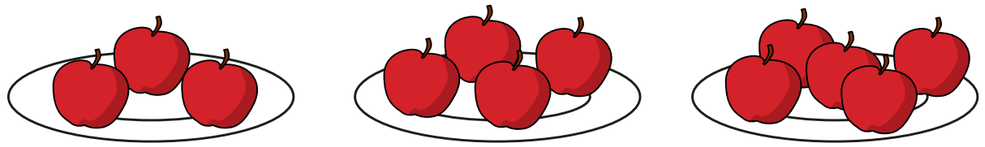

How can Eva make the groups equal?

**6** Draw triangles to match each sentence.

**a)** There are 3 equal groups with 2 in each group.

**b)** There are 2 equal groups with 3 in each group.

What do you notice about your drawings?

© White Rose Maths 2019